Physics Worksheet – Right Hand Rule

1.

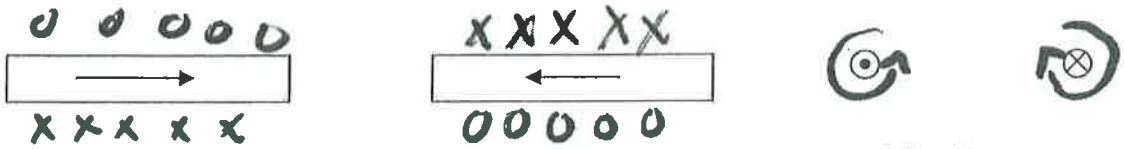

Determine the direction of the magnetic field for each of the following 4 wires.

2.

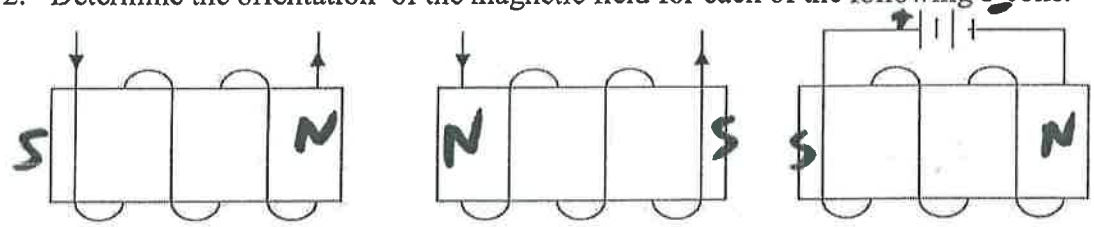

Determine the orientation of the magnetic field for each of the following 3 coils.

3.

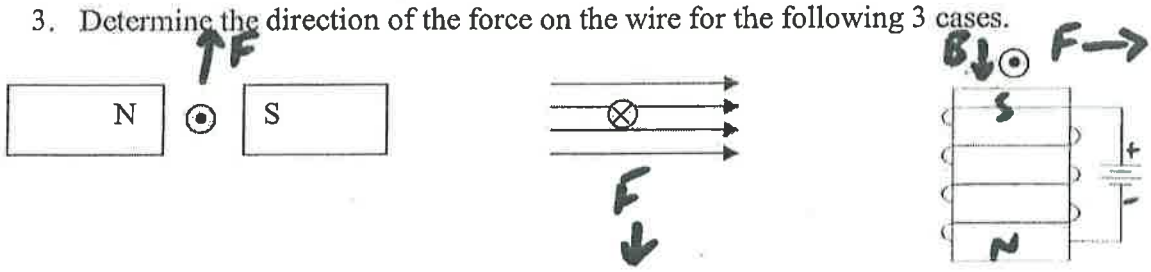

Determine the direction of the force on the wire for the following 3 cases.

4.

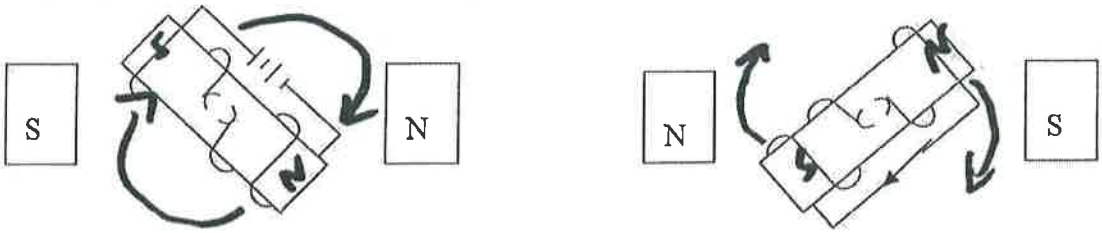

Determine the direction of rotation for each of the following DC motors.

5.

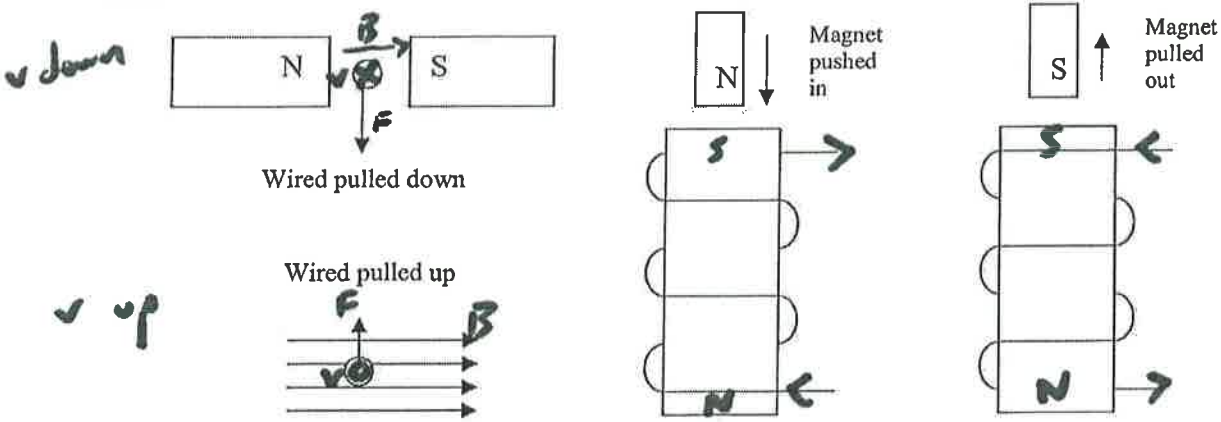

Determine the direction of the induced current – using Lenz's law - for the following 4 cases

1